Class 1

SUMMATIVE ASSESSMENT

MATHS

Term 2

Time : 2 hrs Marks : 60

Name : ..... Section : .....

I. Observe the type of lines in the alphabet. Count and write. 5

lines in the alphabet	———	|	/
A			
E			
M			
H			
Z			

II.

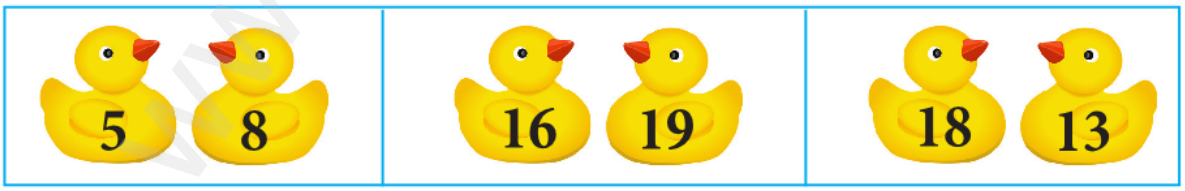

Circle the biggest number in each pair of birds. 3

III.

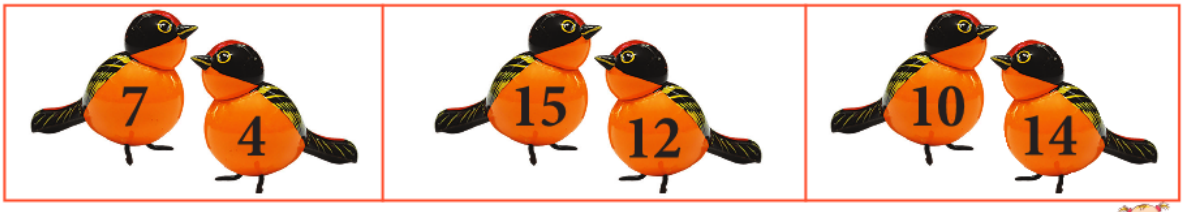

Circle the smallest number in each pair of birds. 3

Kindly send me your questions and answerkeys to us : Padasalai.net@gmail.com

IV.

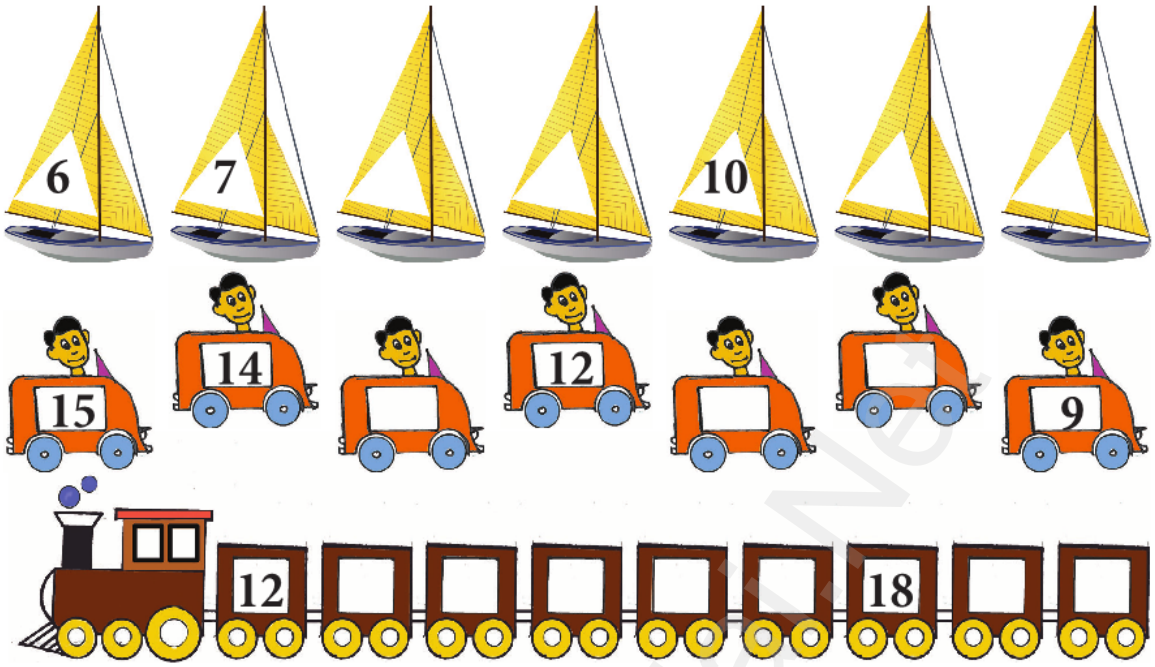

Write the missing numbers in the sequence. 6

V.

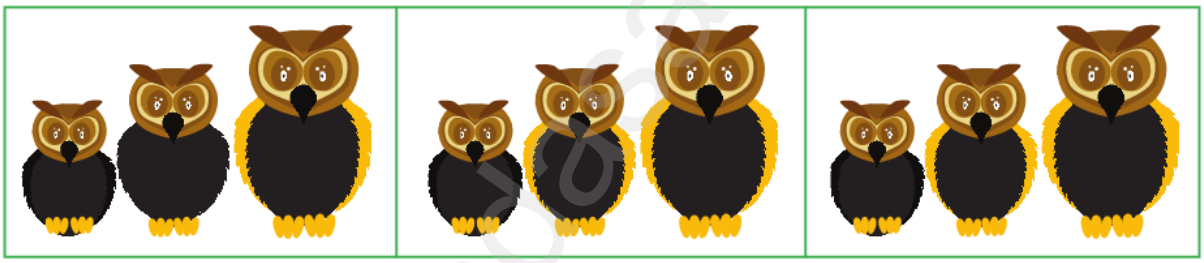

Write the missing numbers. 6

VI.

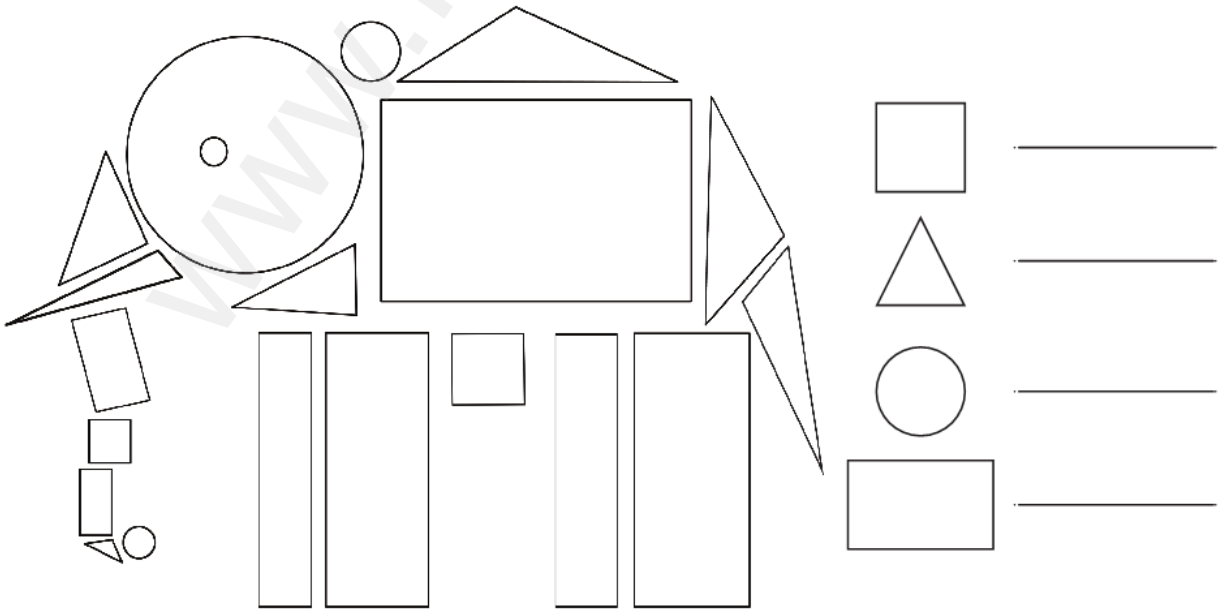

In the given picture, shade the similar shapes with same colour. Count and write them below. 10

Kindly send me your questions and answerkeys to us : Padasalai.net@gmail.com

VII. Add. 6

8 + 5 = ____	12 + 4 = ____	14 + 5 = ____

3 + 9 = ☐

11 + 0 = ☐

17 + 1 = ☐

VIII.

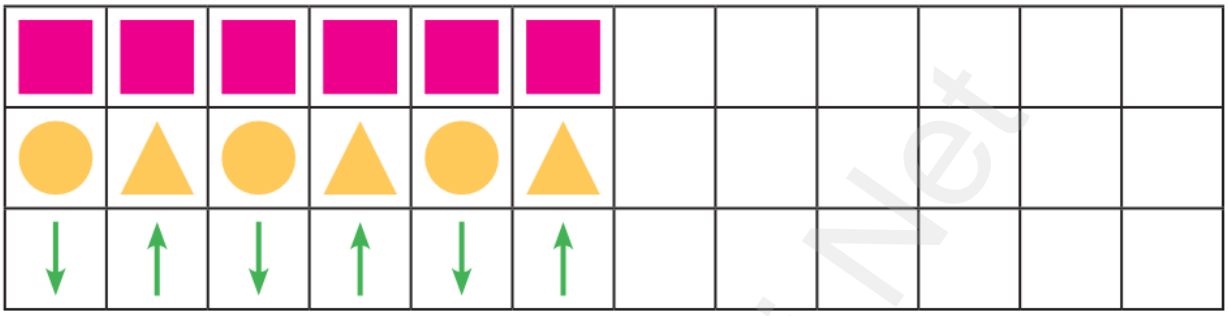

Observe the patterns in shapes. Complete it. 3

IX.

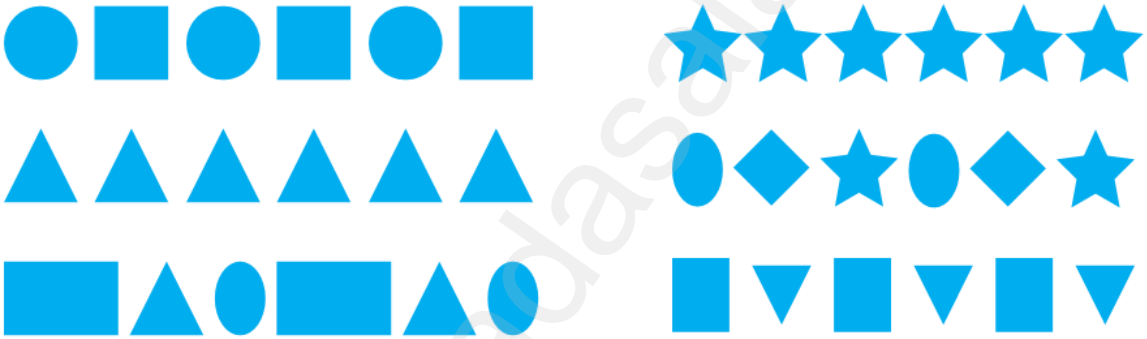

Match the similar pattern. 3

X.

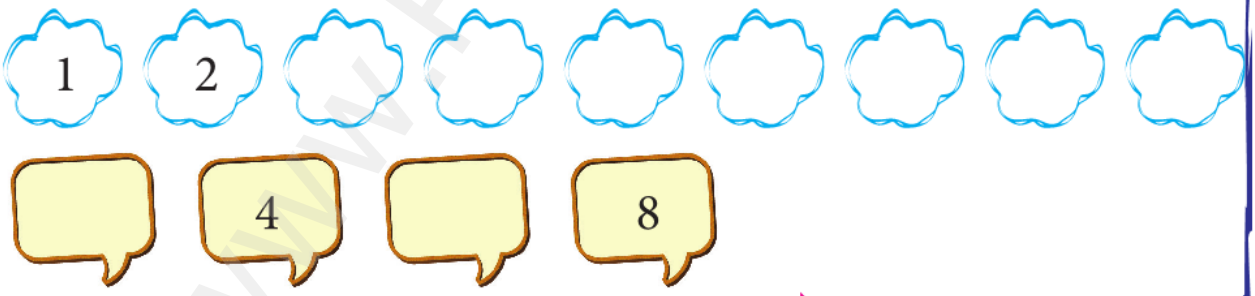

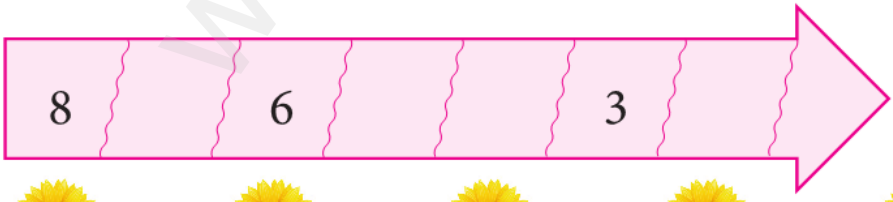

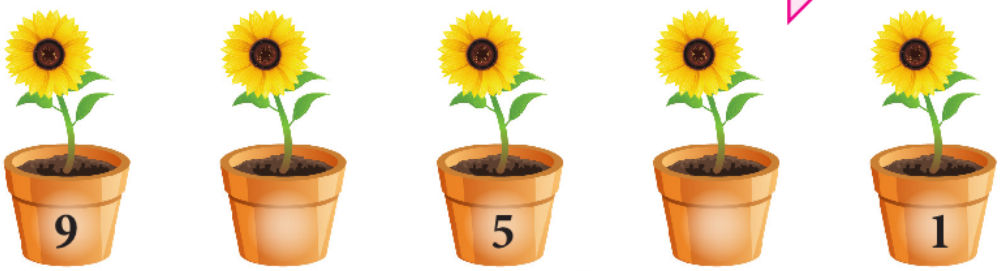

Complete the number patterns. 5

Kindly send me your questions and answerkeys to us : Padasalai.net@gmail.com

XI.

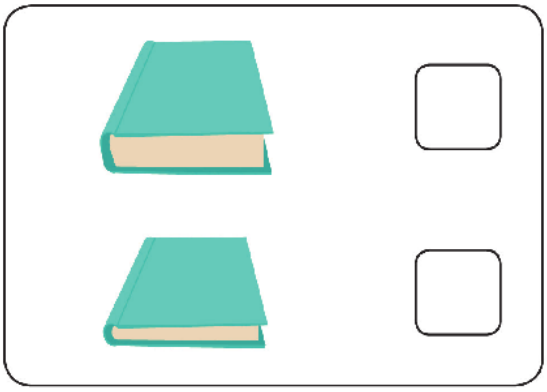

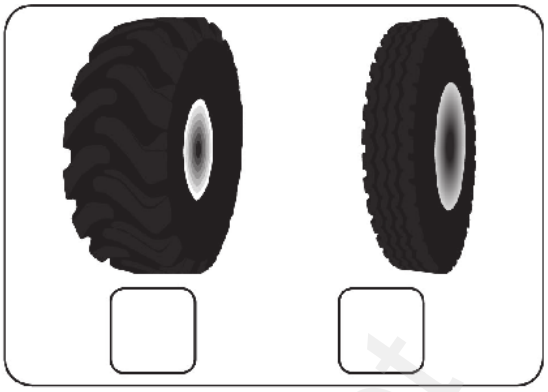

Tick (✓) the thicker book. Tick (✓) the thinner tyre. 2

XII.

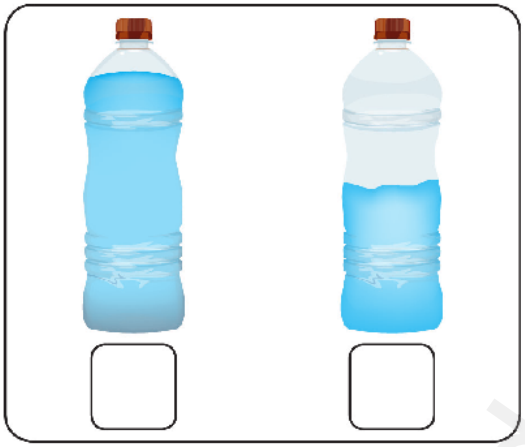

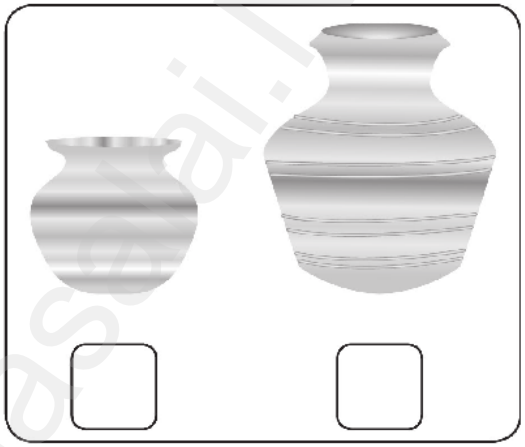

Tick (✓) the bottle that contains less water. Tick (✓) the container that hold more water. 2

XIII.

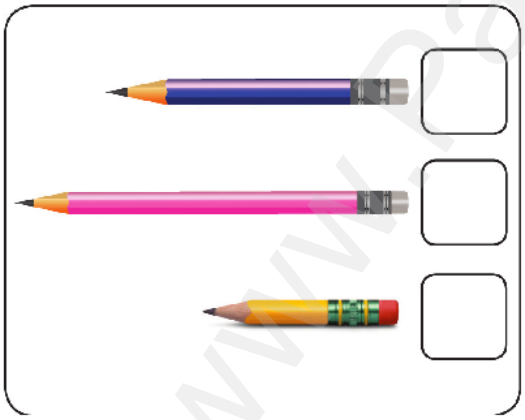

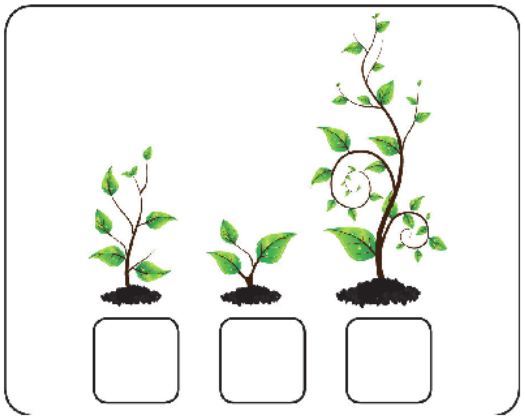

Tick (✓) the shortest. Tick (✓) the tallest. 2

XIV.

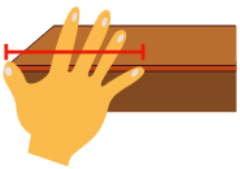

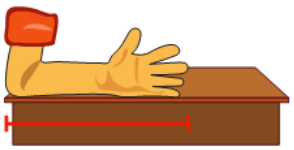

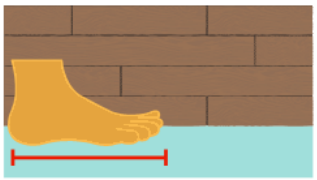

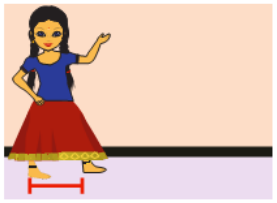

Write the units of measure of the following. 4

Kindly send me your questions and answerkeys to us : Padasalai.net@gmail.com